Newton's Laws: Using the Main Ideas

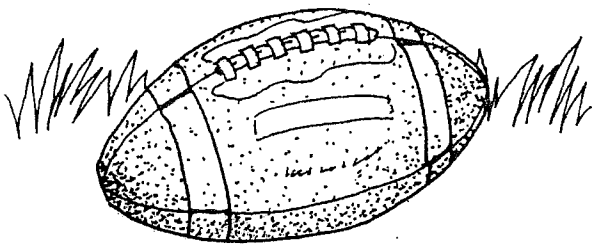

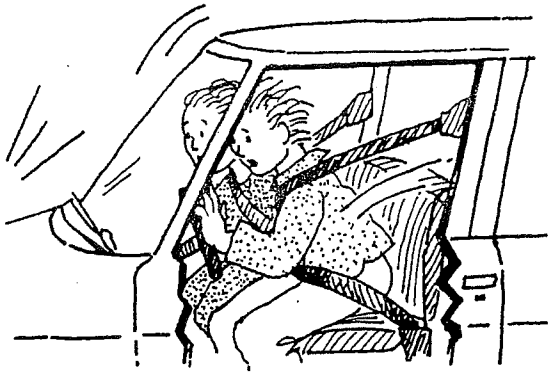

Look carefully at the illustrations below. Decide which of Newton's laws is illustrated in each example. Then explain how the situation illustrates the law.

1. _____

2. _____

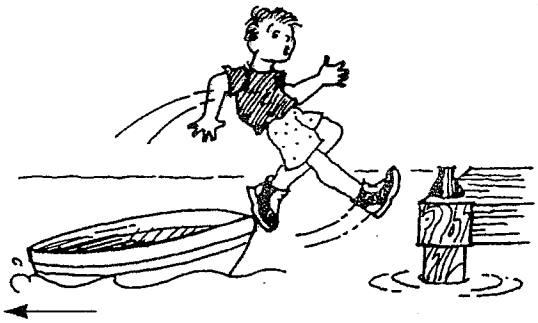

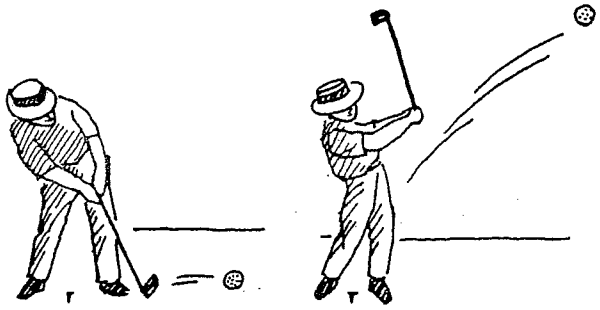

3. _____

4. _____

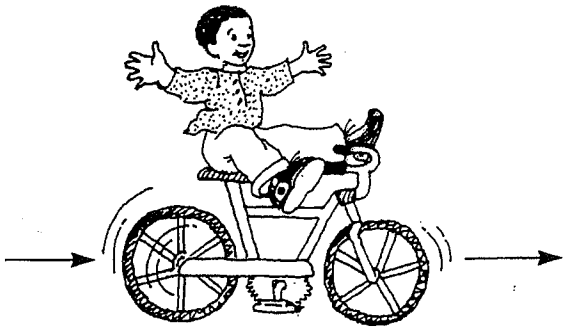

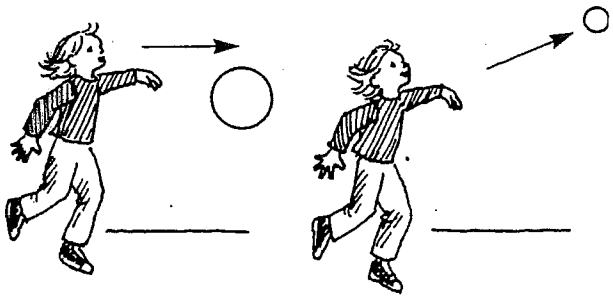

5. _____

6. _____